Name:

Exam Style Questions

Constructions

Corbettmaths

Equipment needed: Pencil, Ruler, Pair of Compasses

Guidance

1. Read each question carefully before you begin answering it.
2. Check your answers seem right.
3. Always show your workings

Video Tutorial

www.corbettmaths.com/contents

Videos 72, 73, 74, 78, 79, 80

Answers and Video Solutions

© Corbettmaths 2024

1.

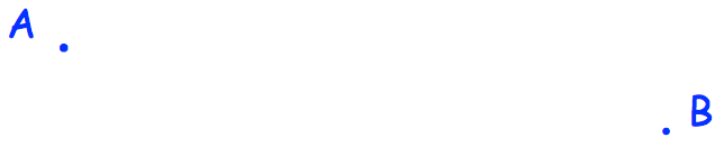

Use ruler and compasses to construct the perpendicular bisector of AB.
You **must** show clearly all your construction arcs.

(2)

2.

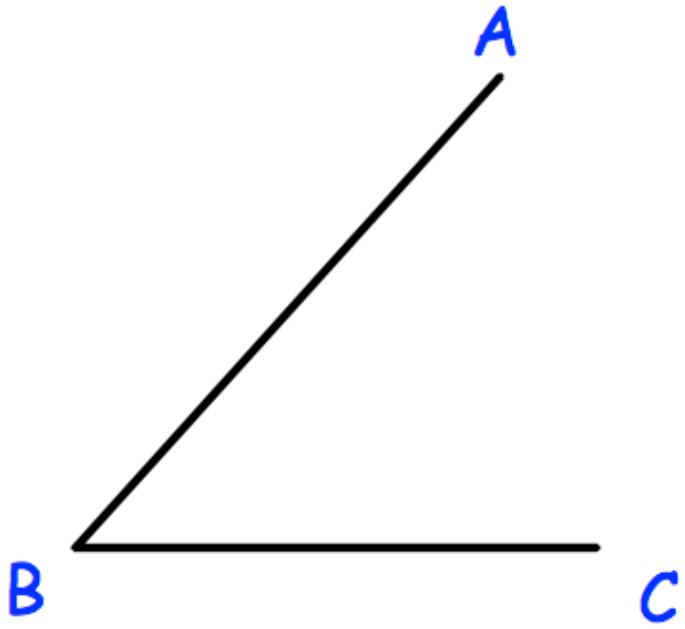

Using ruler and compasses, construct the bisector of angle ABC.

(2)

© Corbettmaths 2024

3.

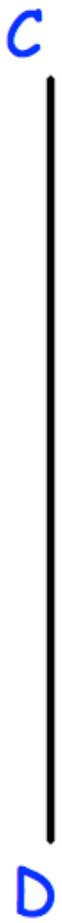

The line CD is drawn above.

Use ruler and compasses to construct the perpendicular bisector of CD.
You **must** show clearly all your construction arcs.

(2)

© Corbettmaths 2024

4.

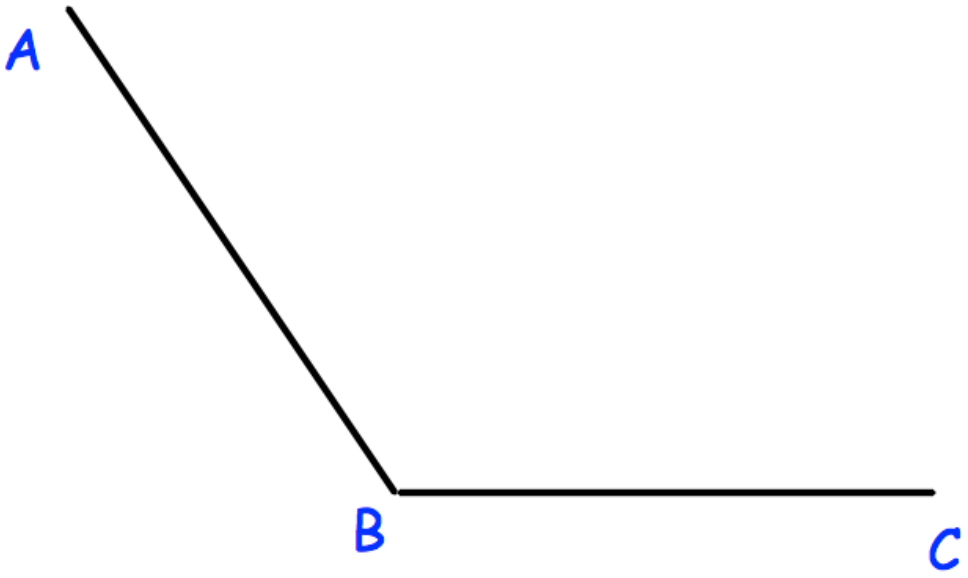

Using ruler and compasses, construct the bisector of angle ABC.

(2)

© Corbettmaths 2024

5.

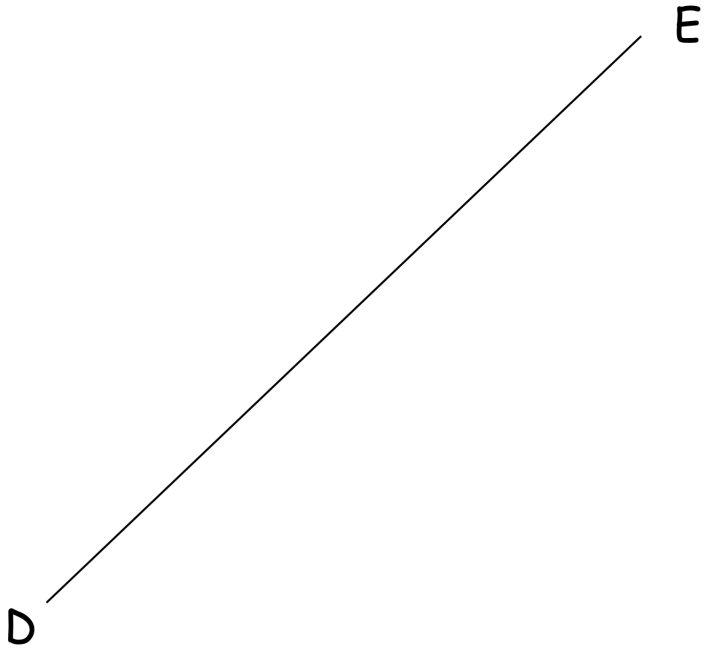

Use a ruler and compasses to construct the perpendicular bisector of DE.

(2)

© Corbettmaths 2024

6.

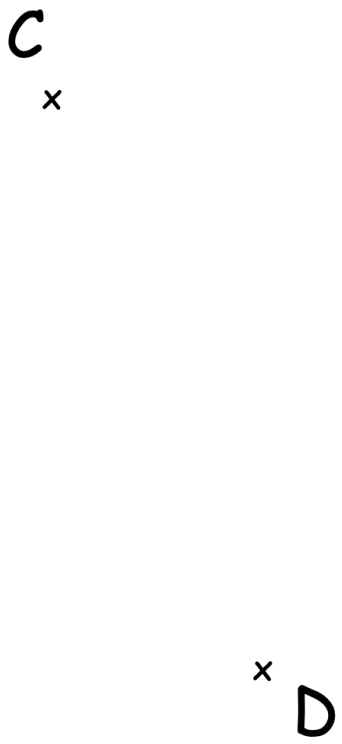

Shown below are points C and D.

Construct a locus of points that are equidistant from points C and D.

(2)

© Corbettmaths 2024

7.

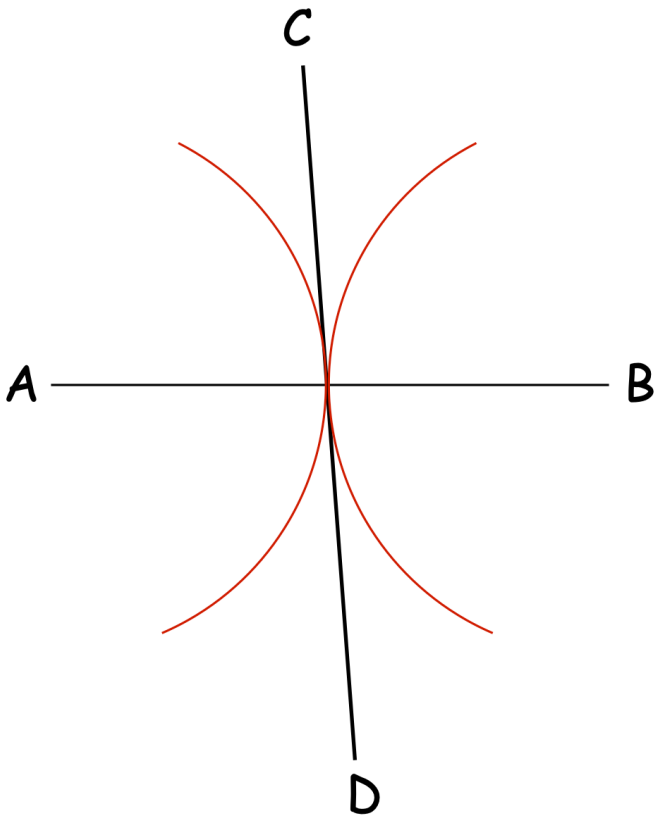

Theodore was asked to construct the perpendicular bisector of the line AB.

He has labelled his answer, CD.

Explain Theodore's mistake.

.....

.....

.....

(1)

© Corbettmaths 2024

8. In the space below, use ruler and compasses to construct an equilateral triangle with sides of length 5cm.

(2)

© Corbettmaths 2024

9.

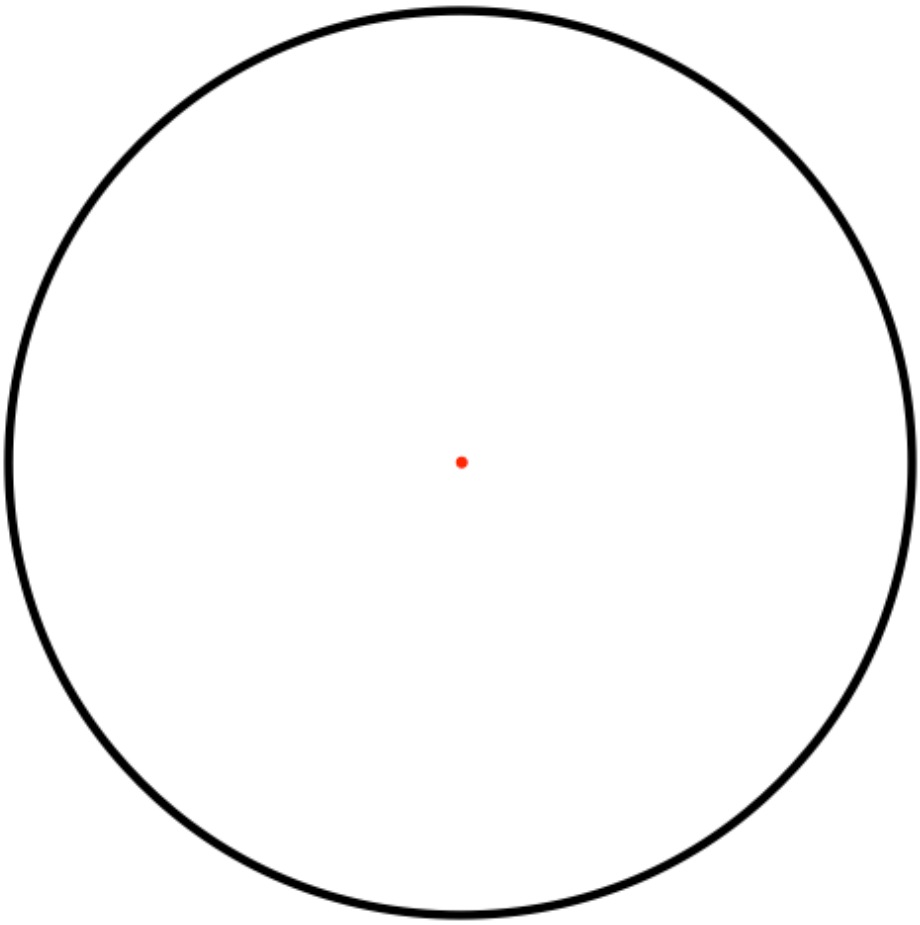

Use a ruler and compasses to construct a regular hexagon that is inscribed in the circle below.

(2)

© Corbettmaths 2024

10.

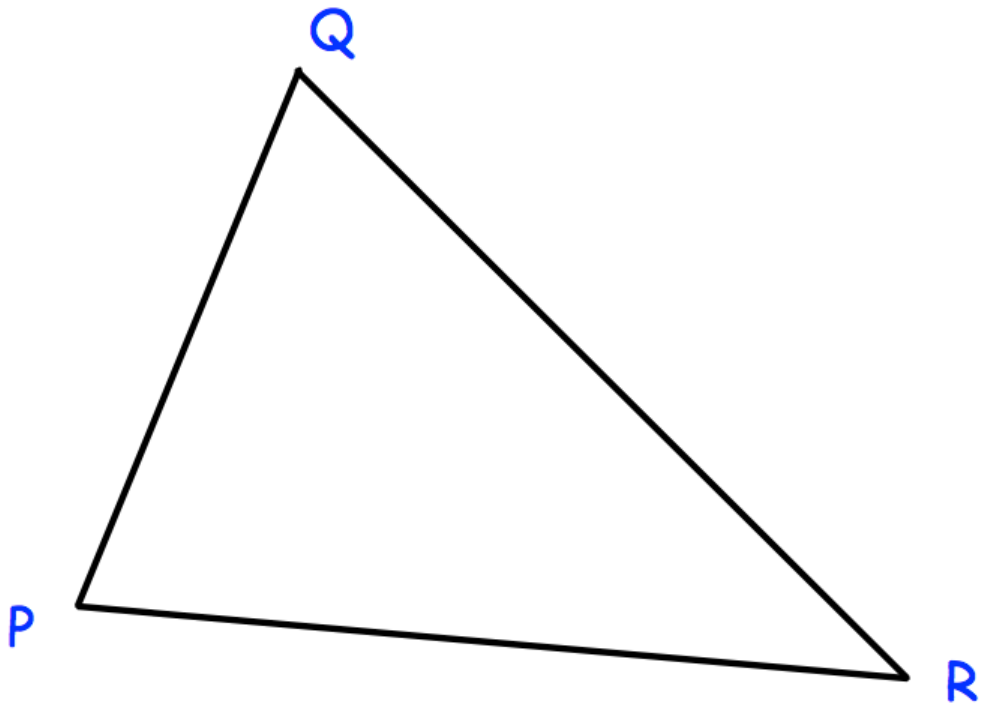

The diagram shows a triangle, PQR.

(a) Using a ruler and compasses only, construct the perpendicular bisector of PR.
You **must** show clearly all your construction arcs.

(2)

(b) Repeat this construction on another side of the triangle.

(1)

(c) The point of intersection of the two bisectors is the centre of the circle that passes through P, Q and R.

Draw this circle.

(2)

© Corbettmaths 2024

11.

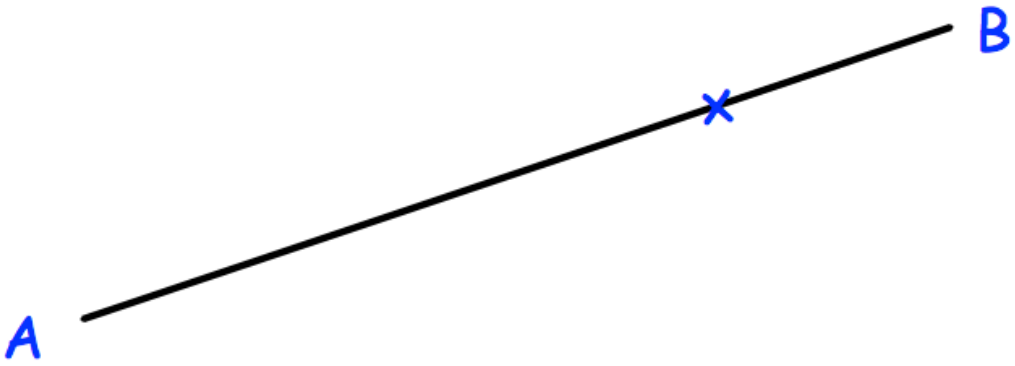

Use a ruler and compasses to construct the perpendicular to the line segment AB that passes through the point P.

You must show all construction lines.

(2)

© Corbettmaths 2024

12.

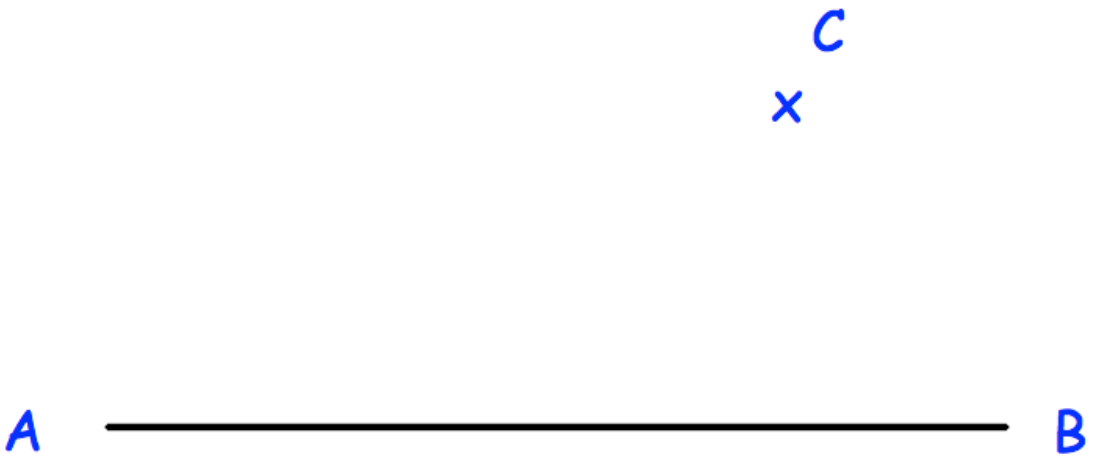

Use a ruler and compasses to construct the perpendicular from the line segment AB to the point C.

You must show all construction lines.

(2)

© Corbettmaths 2024

13.

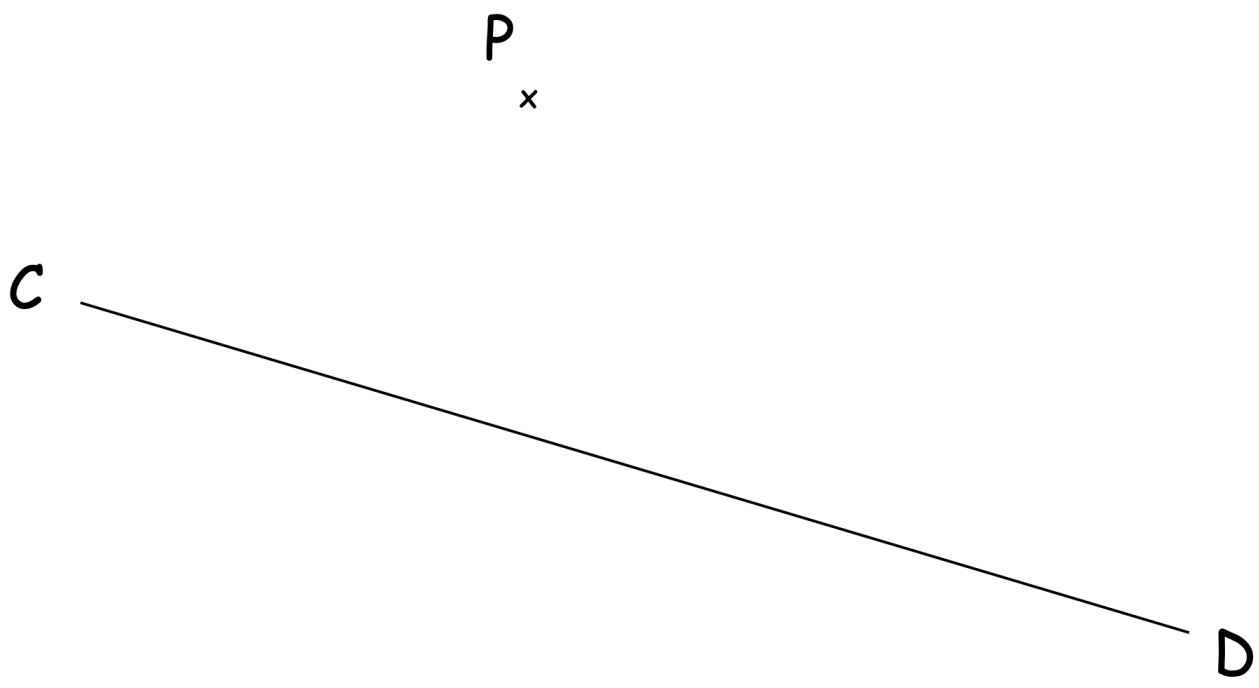

Construct the perpendicular from the point P to the line CD.

You must show all construction lines.

(2)

© Corbettmaths 2024